LAVORIAMO CON GLI ANGOLI

✐A. Anche le lancette degli orologi formano angoli. Guarda le lancette e scrivi se formano un angolo **acuto**, **ottuso**, **retto**, **piatto** o **giro**.

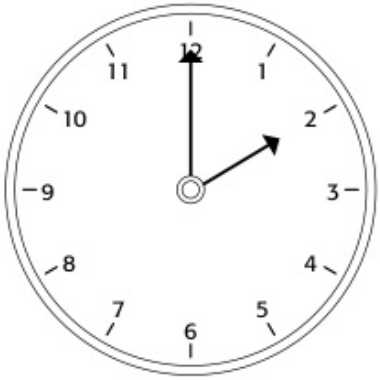

Angolo _____

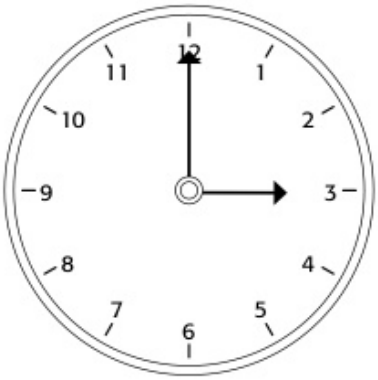

Angolo _____

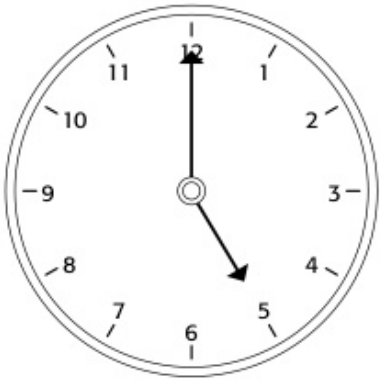

Angolo_____

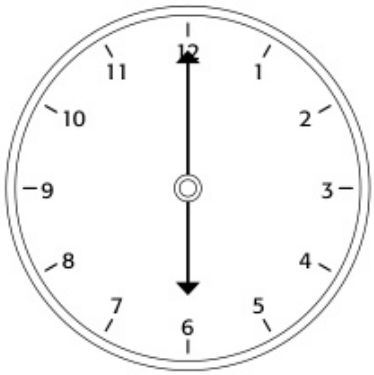

Angolo_____

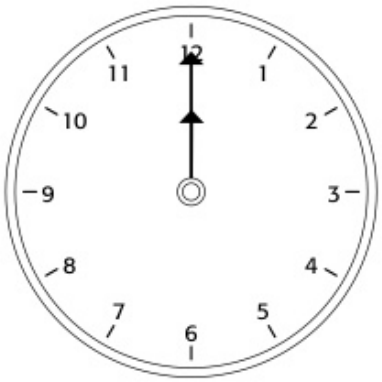

Angolo_____

✐B. Ripassa di rosso il **vertice**, di verde i **lati** e di azzurro l'**ampiezza** dei seguenti angoli; con il goniometro misura l'ampiezza e scrivi il valore in gradi.

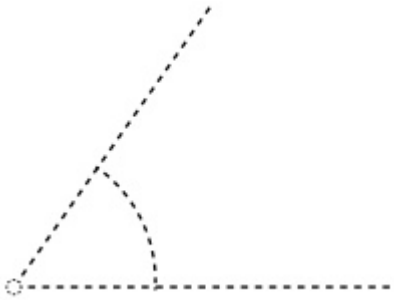

Ampiezza di _____

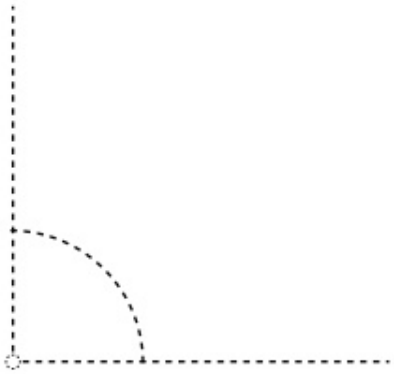

Ampiezza di _____

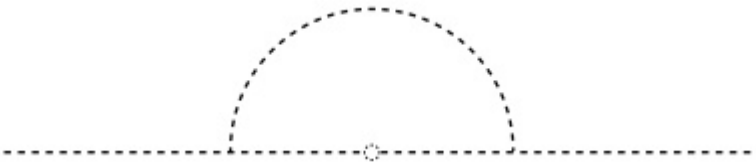

Ampiezza di _____

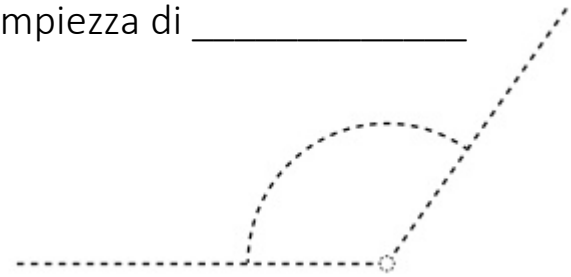

Ampiezza di _____