MI ESERCITO E COMPRENDO IL VALORE POSIZIONALE DEI NUMERI

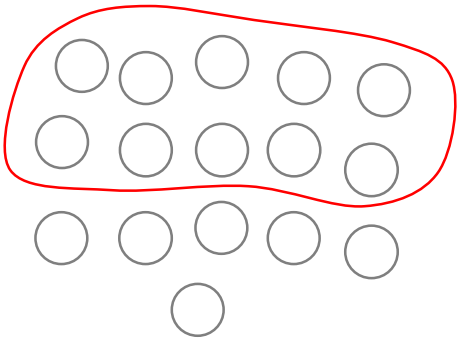

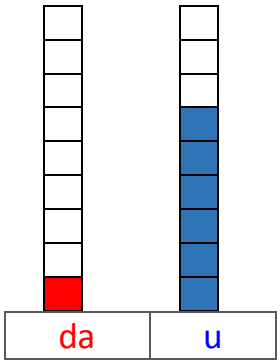

✐Raggruppa in base dieci, rappresenta sull'abaco, scrivi il numero in cifra nella tabella e infine in lettere.

1	6
da	u

sedici

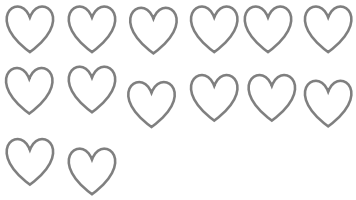

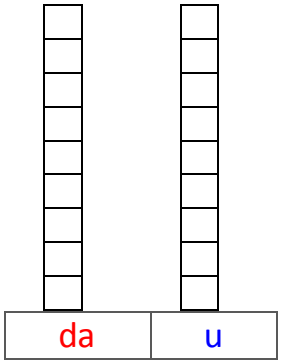

da	u

_____

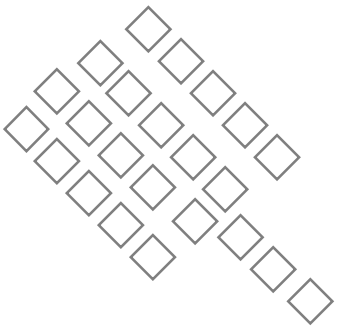

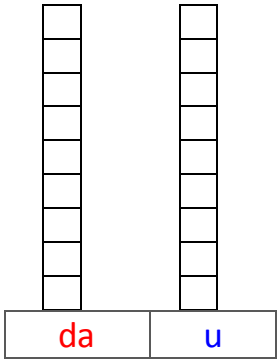

da	u

_____

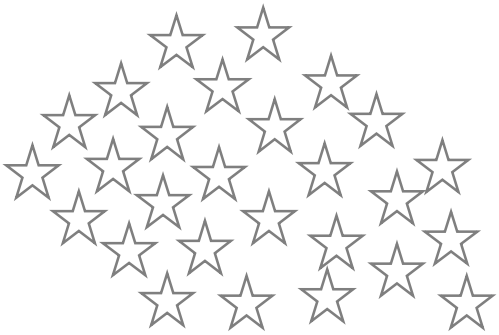

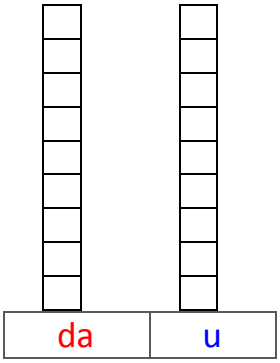

da	u

_____

✐Continua tu, sul quaderno, anche con i numeri oltre il venti.