UGUALI O EQUIPOTENTI?

✎CONFRONTA GLI INSIEMI **A** E **B** SCRIVENDO CORRETTAMENTE I SIMBOLI **EQUIPOTENTE** ≡ E **UGUALE** = .

A 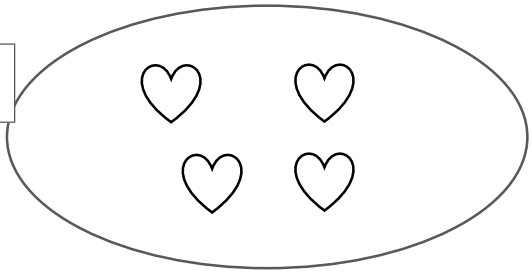 ☐ 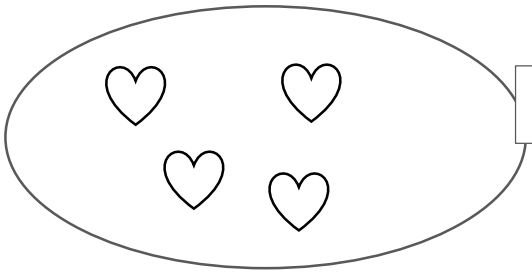 B

A 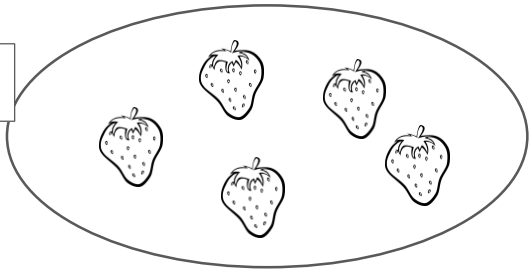 ☐ 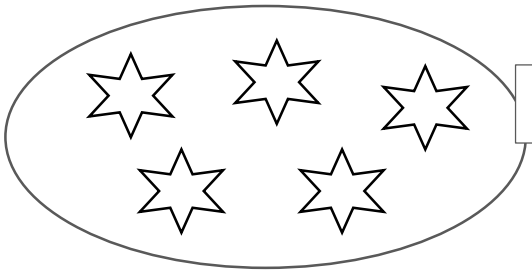 B

A 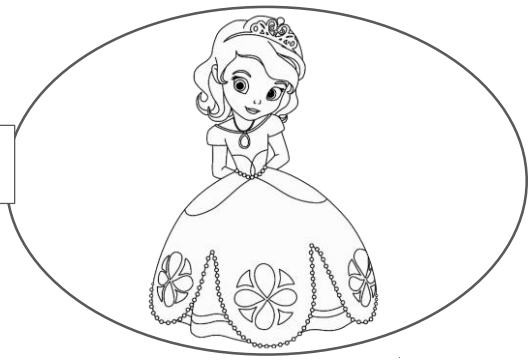 ☐ 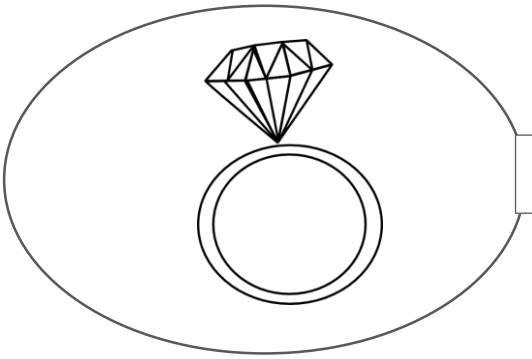 B

A 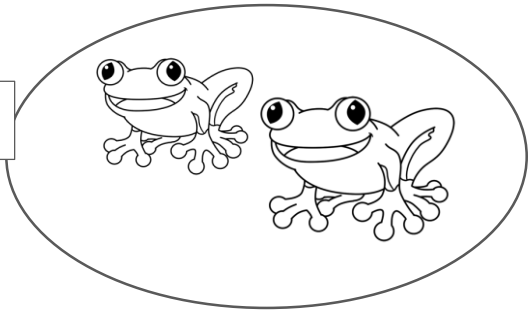 ☐ 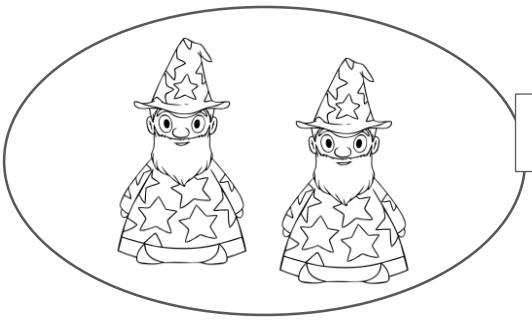 B

A 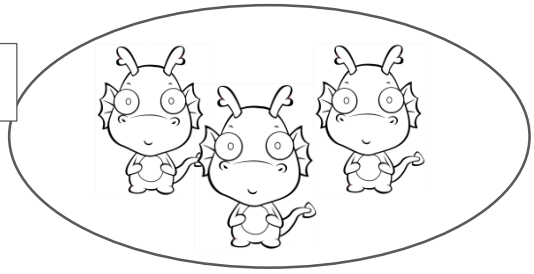 ☐ 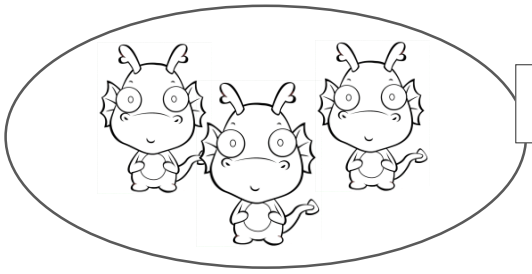 B